Name : _____ Date:_____

Comparing Decimals Using Pictures

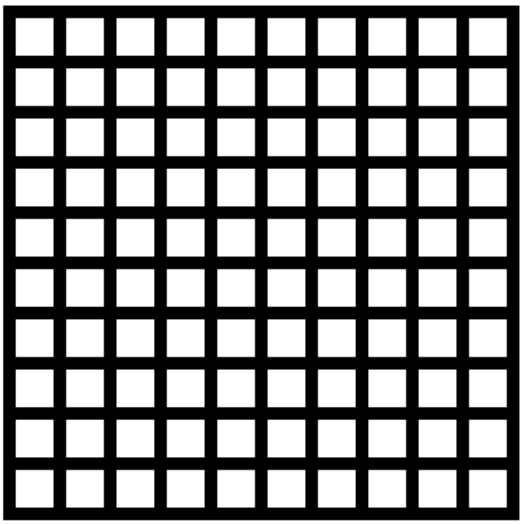

Shade each brownie and compare using <,>, or =.

0.4

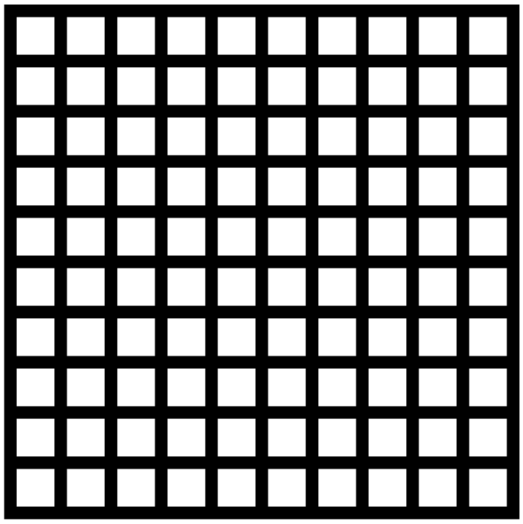

0.25

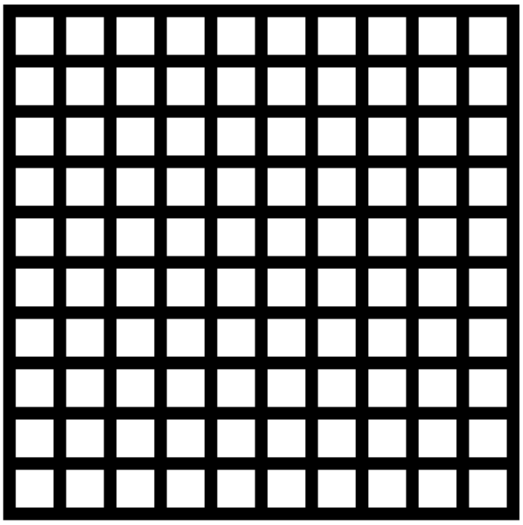

0.37

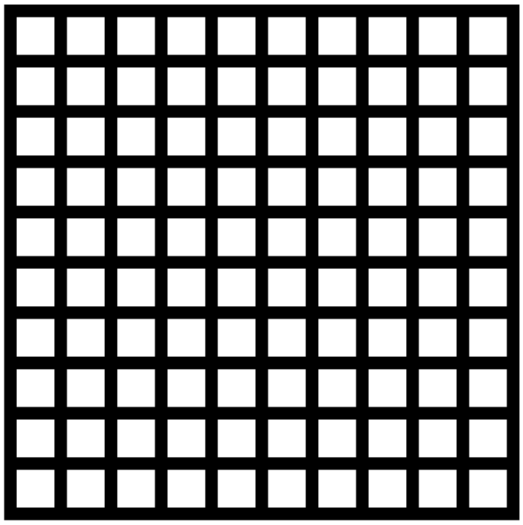

0.8

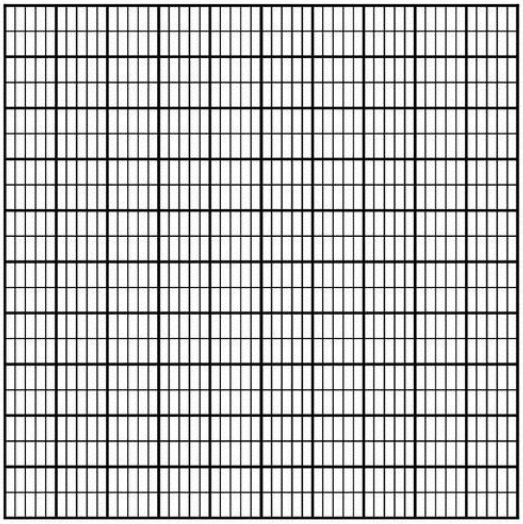

0.371

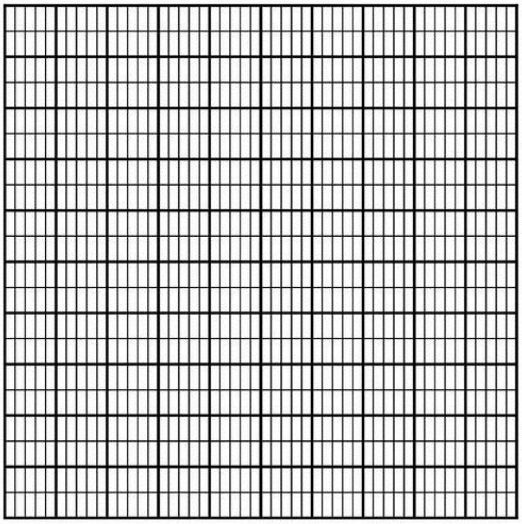

0.56

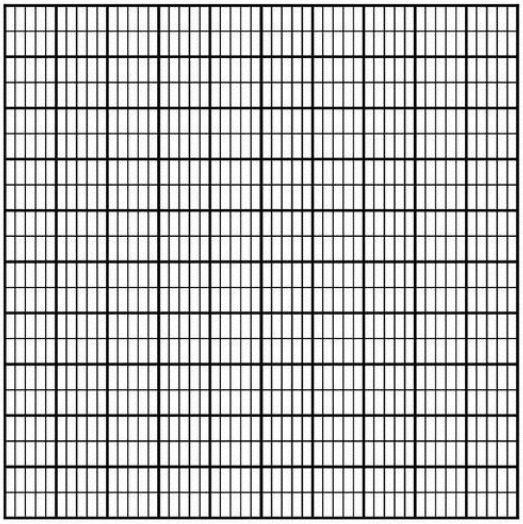

0.72

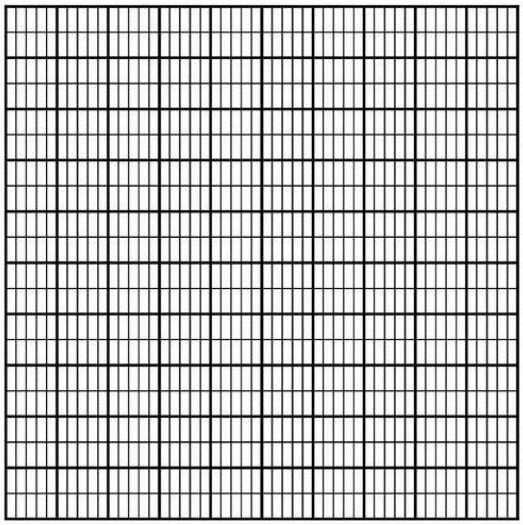

0.242

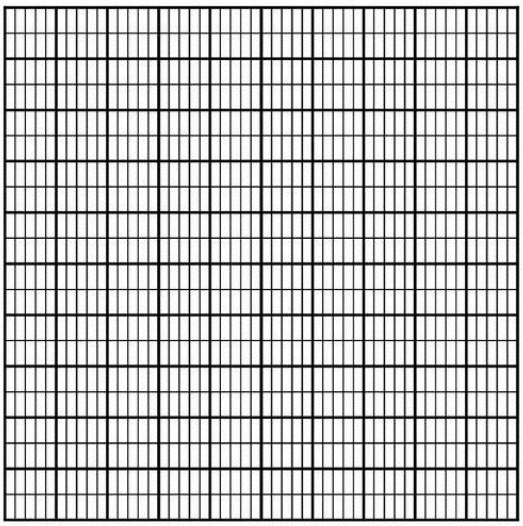

0.098

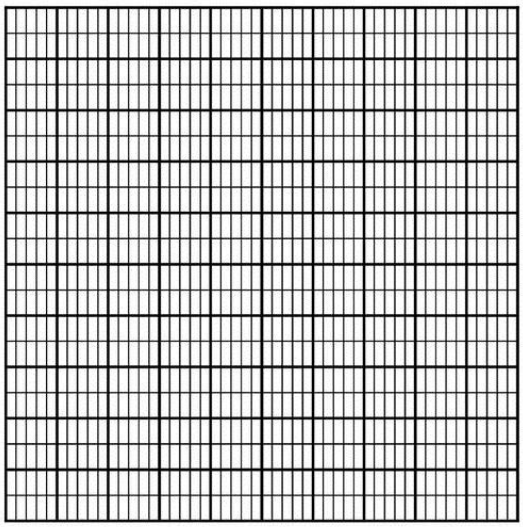

0.1

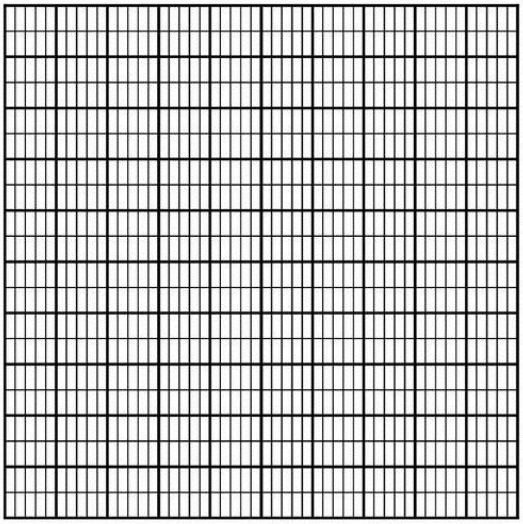

0.3

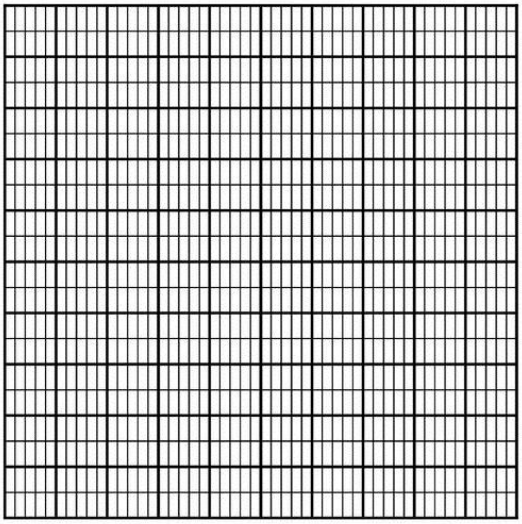

0.234

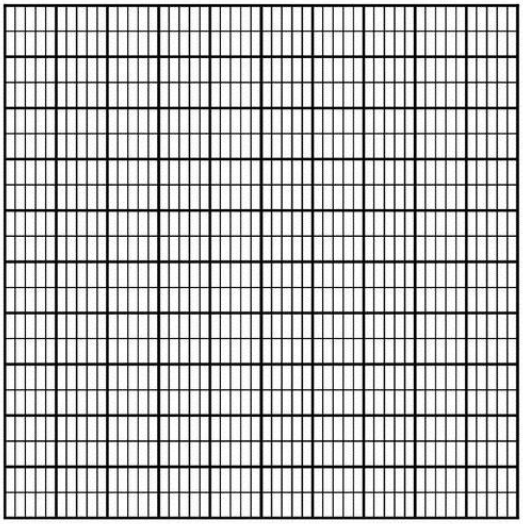

0.08

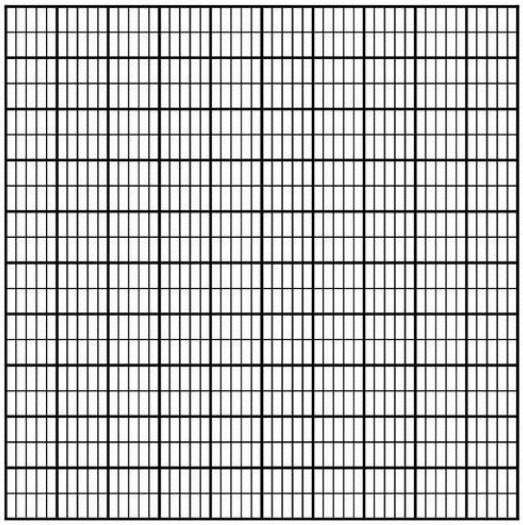

0.062

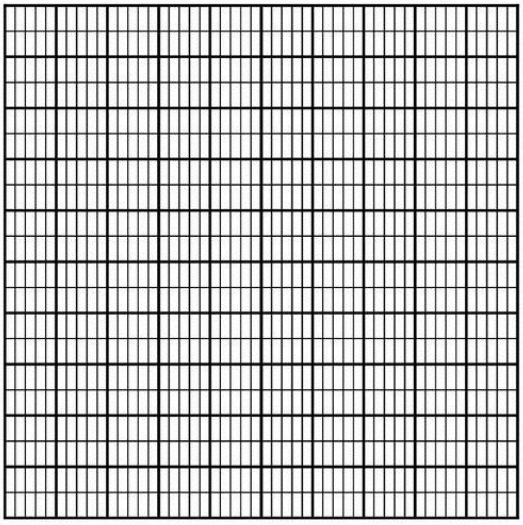

0.6

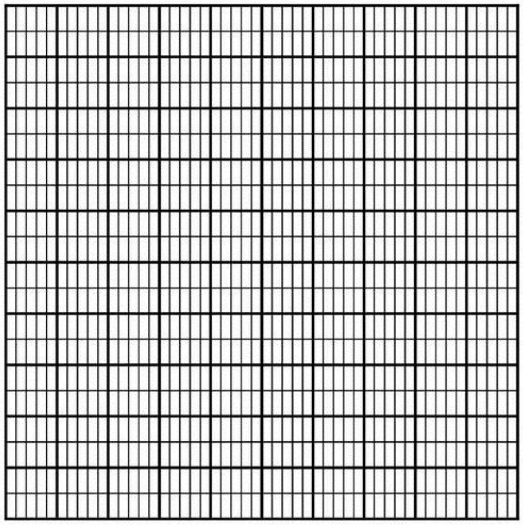

0.60